Number Shape Addition within 10

Use the number shapes to work out the answers to each addition question.

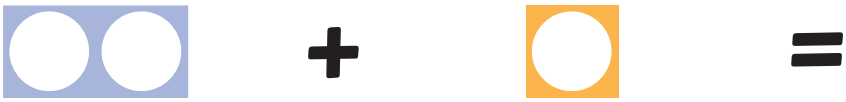

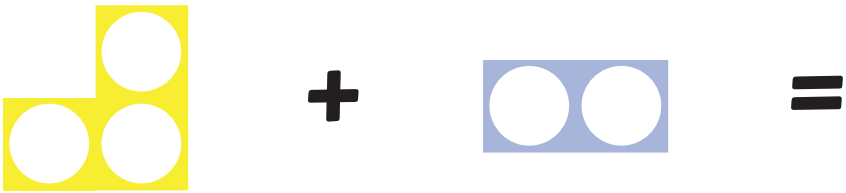

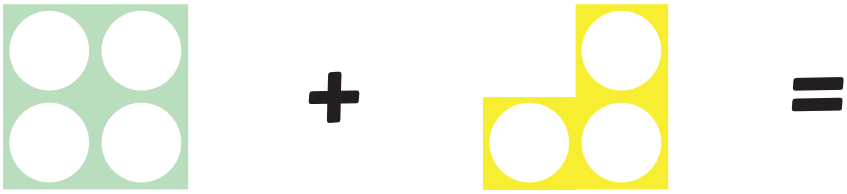

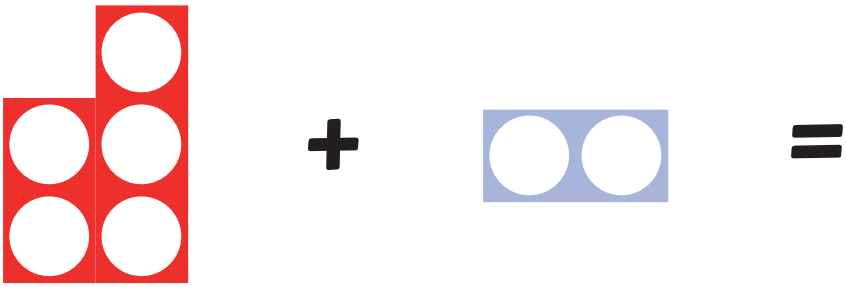

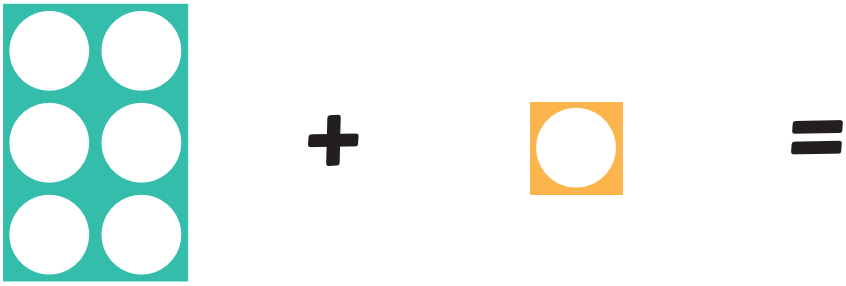

visit twinkl.com

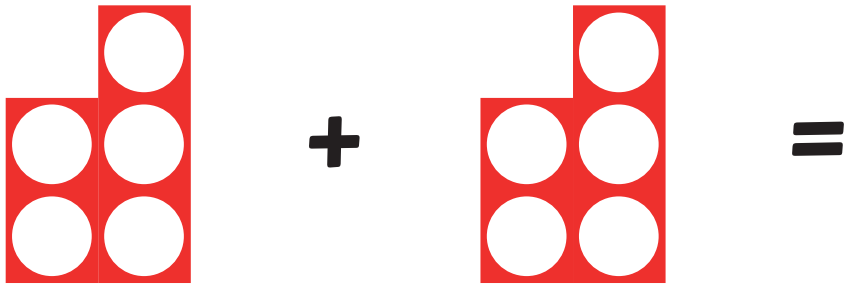

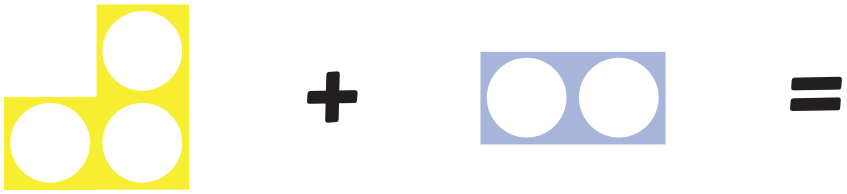

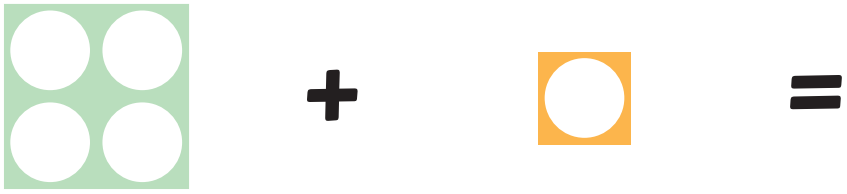

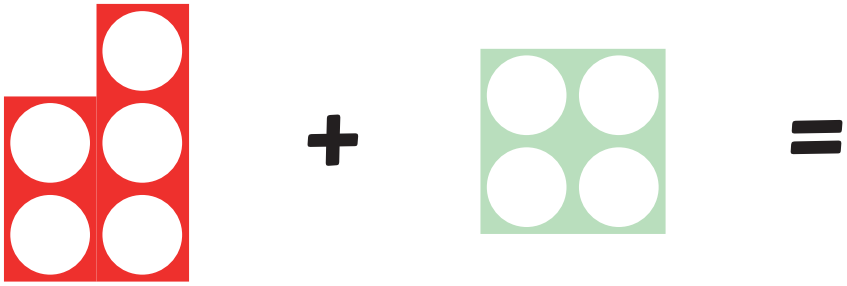

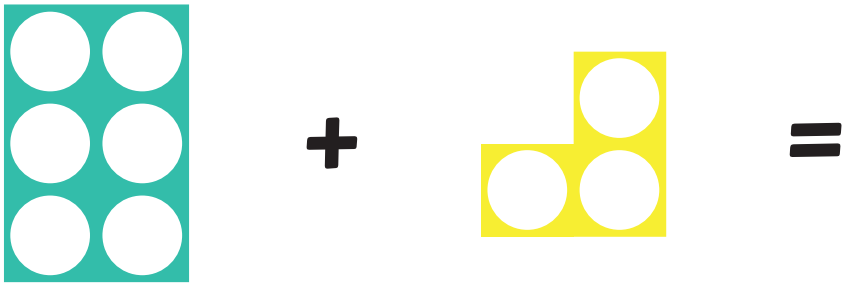

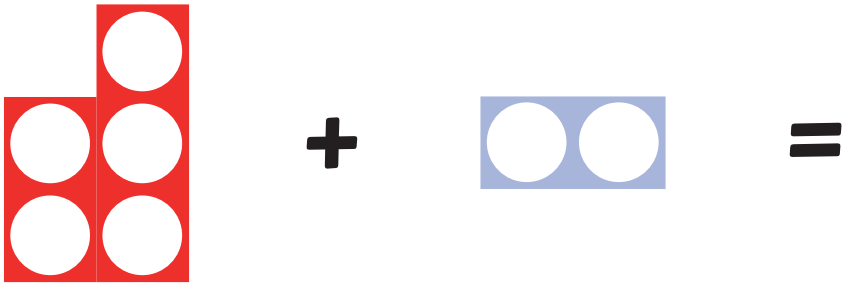

visit twinkl.com

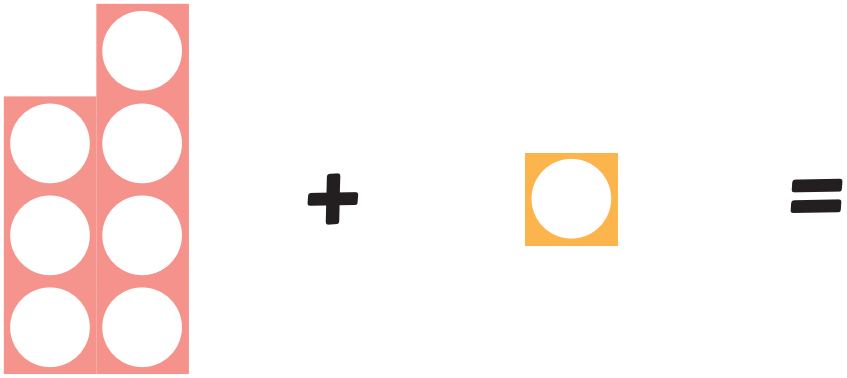

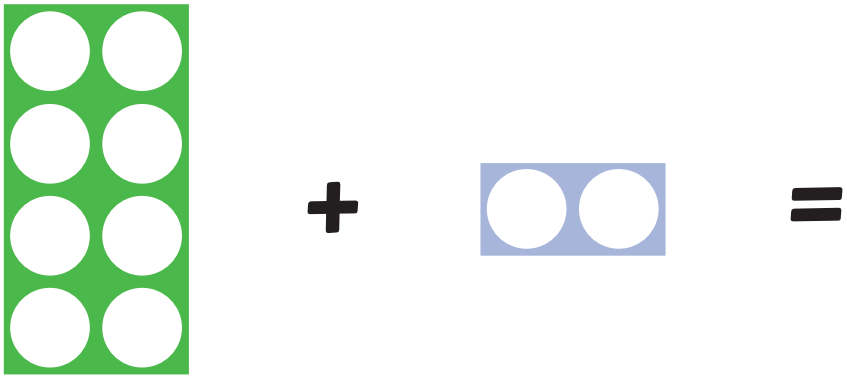

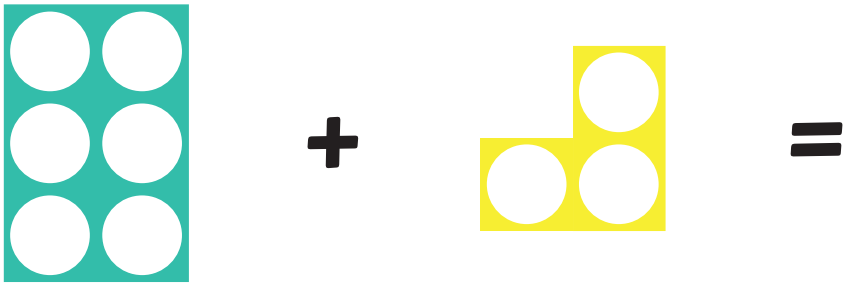

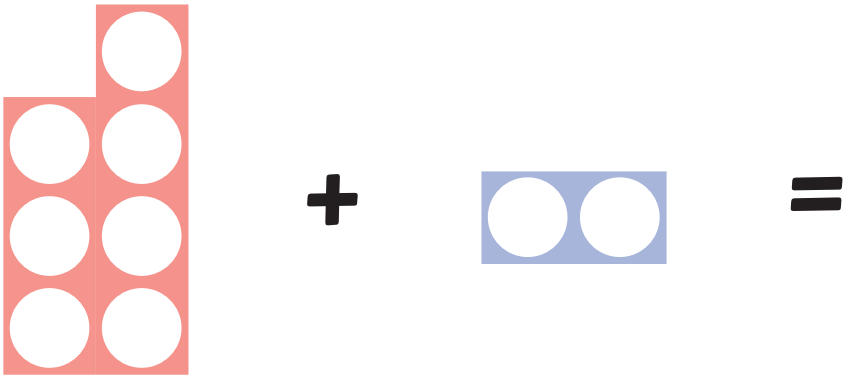

visit twinkl.com

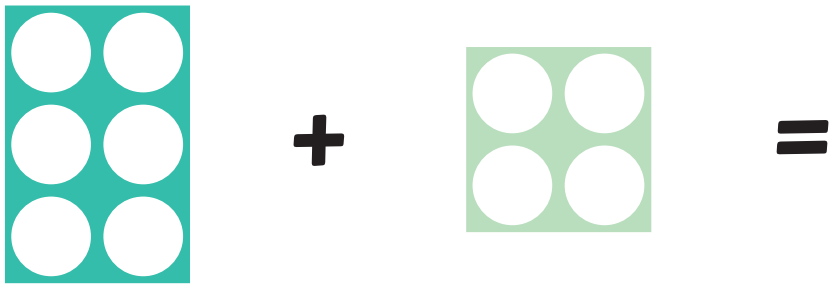

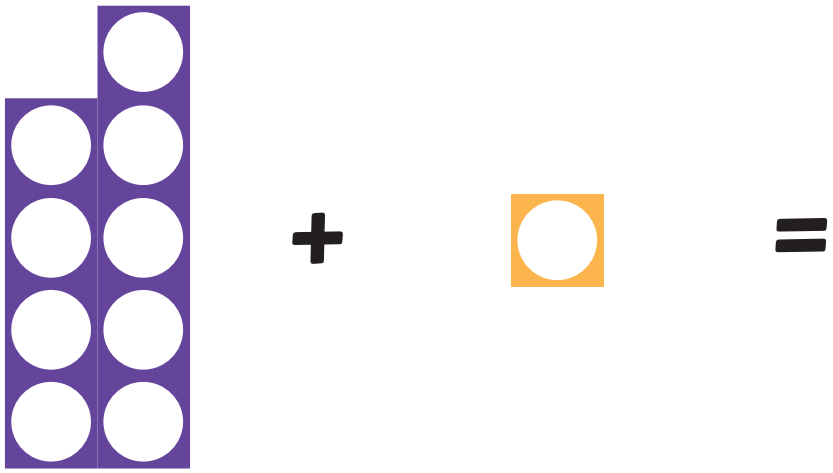

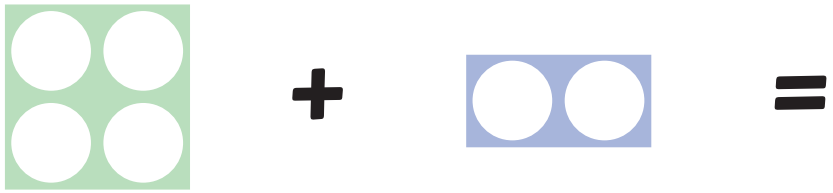

visit twinkl.com