Number - Addition and Subtraction Assessment

3.2

Created by **mathsframe.co.uk**

Total Marks (out of 30)	

Name	
Date	

Section 1:

add and subtract numbers mentally, including: a three-digit number and ones, a three-digit number and tens and a three-digit number and hundreds

1 The numbers in these sequences increase by the same amount each time.

Write the missing numbers.

162	168	174	180	
189	192	195	198	
	210	250	290	

4 marks

MATHSFRAME.co.uk

v1 created 4/1/17

2 Complete the calculations.

703	+	40	=	
198	+	5	=	
	+	6	=	723
421	+	300	=	
	+	480	=	980
389	+		=	419
	+	600	=	709

7 marks

3 Underline the **two numbers** that add together to make **500**

370 420 30 460 50 80

1 mark

Section 2:

add and subtract numbers with up to three digits, using formal written methods of columnar addition and subtraction

4 Calculate 285 + 64

Show your method

2 marks

5 Calculate 608 + 386

Show your method

2 marks

6 Write the missing digits.

	2	☐	3
+	6	5	7
	☐	9	☐

2 marks

v1 created 4/1/17

7 Calculate 628 - 47

Show your method

2 marks

8 Calculate 419 - 125

Show your method

2 marks

9 Write the missing digits.

	6		9
-		5	6
	2	3	

2 marks

Section 3:

solve problems, including missing number problems, using number facts, place value, and more complex addition and subtraction

10 At St Mary's School there are **85 children** in the juniors and **60 children** in the infants.

How many children are there altogether?

1 mark

11

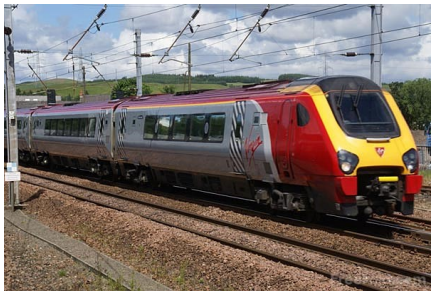

There are **235** people on a train.

86 people get off.

How many people are left on the train?

Show your method

2 marks

v1 created 4/1/17

12 Jack bought a book for **£3.95** and a pen for **60p**

He paid with a **£5** note.

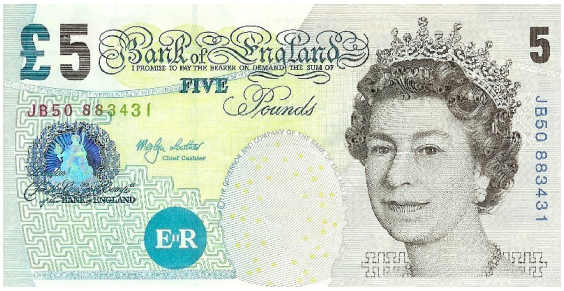

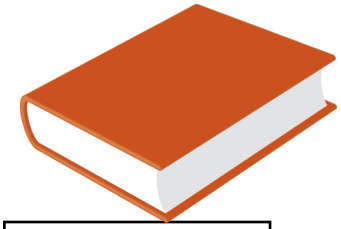

£3.95

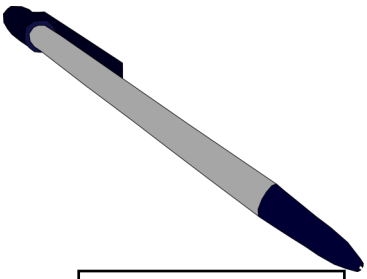

60p

How much change did he get?

Show your method

3 marks

v1 created 4/1/17